THE DIRECTORATE FOR QUALITY AND STANDARDS IN EDUCATION
Department of Curriculum Management
in collaboration with
BirdLife Malta

A visit to Wied il-Lunzjata

Fieldwork for Year 3 Primary

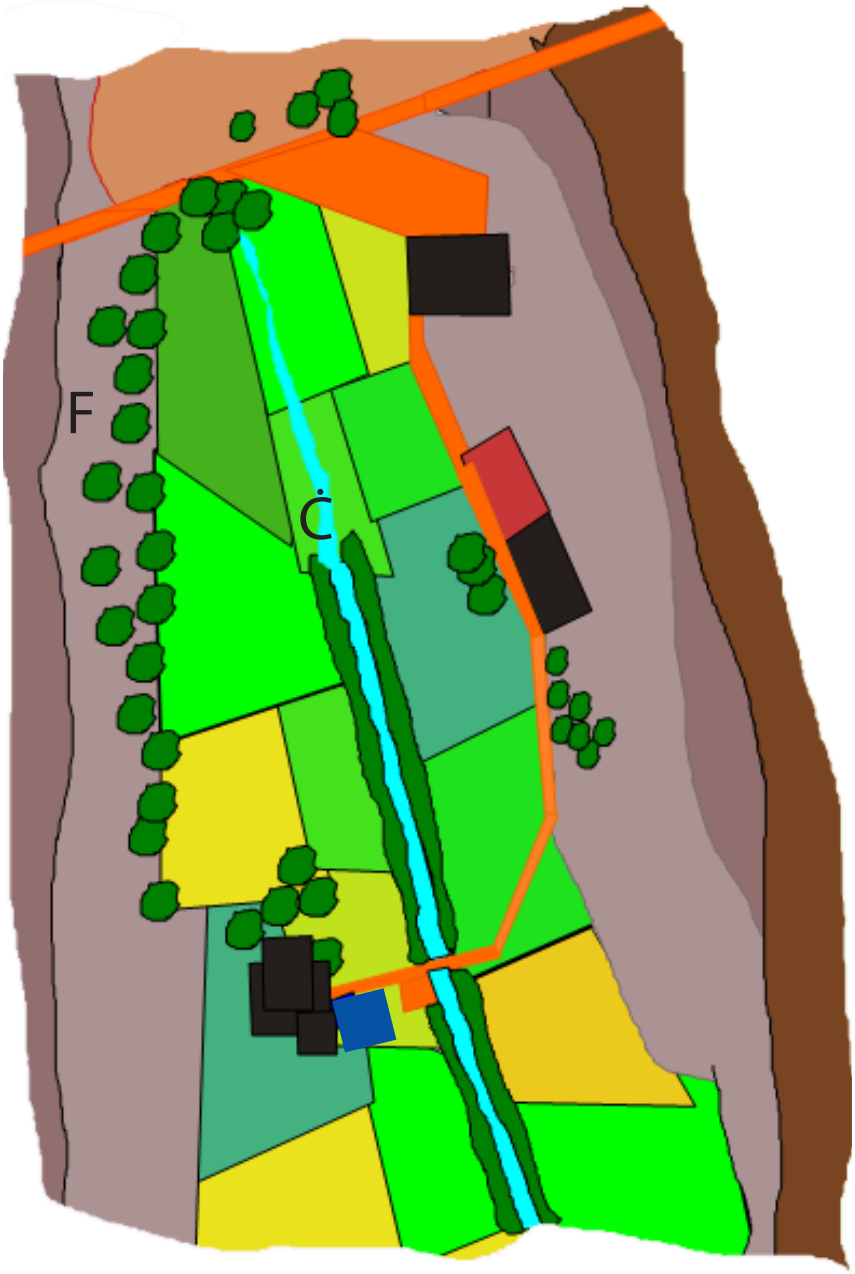

Name: _____

Date: _____

Class: _____

A. We have arrived

1. This place is called Wied (il-Mielaħ - il-Lunzjata - il-Kbir).

2. To go down the valley, we have to go through:

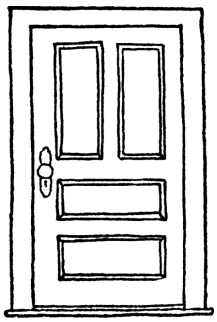

☐ a door

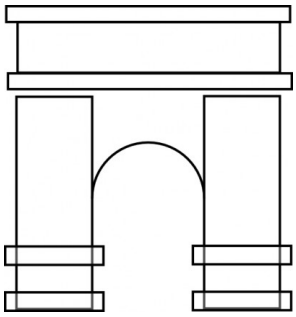

☐ an archway

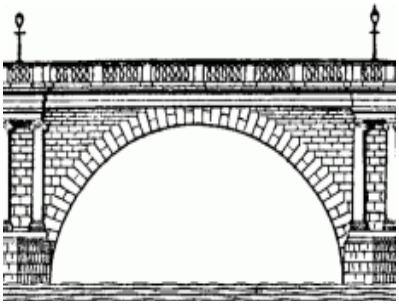

☐ a bridge

3. Mark the things you observe in the valley.

water	
sand	
reeds	
the sea	
grass	
stones	
soil	
a cave	
trees	

4.

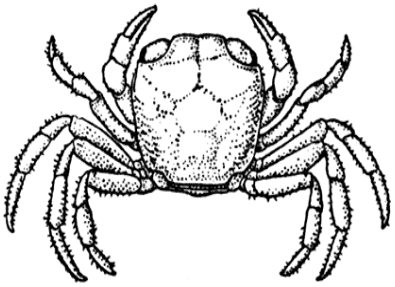

This animal lives in part of the valley. Is it:

a spider ☐

a beetle ☐

a crab ☐

It can be found in:

the grass ☐ the trees ☐ the water ☐

5. Keep your eyes closed for a minute, then mark the sounds you hear.

people talking ☐

birds chirping/singing ☐

the wind ☐

cars ☐

farming tools ☐

6. Now let us examine the rocky sides.

- Is the rock smooth? **yes** ☐ **no** ☐
- Look closely at the rock. Which one of the 2 pictures does it resemble more?

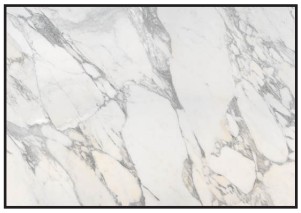

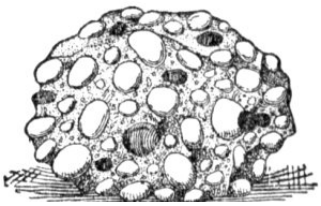

- Plants grow on the rocky sides.

true ☐ **false** ☐

B. Best behaviour

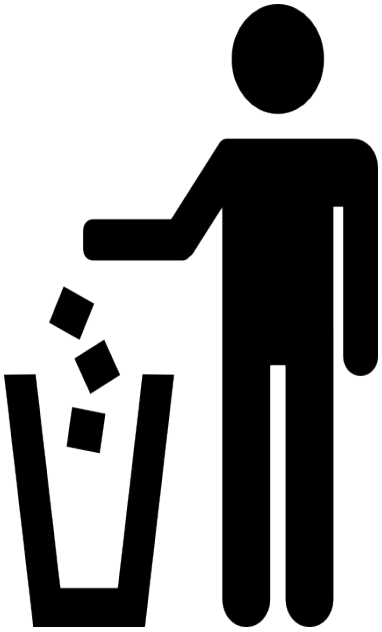

When we go out into the countryside, we should be careful not to do any damage. Mark with an X the things we should not do.

1. we talk softly	
2. we cut the flowers	
3. we remove stones from rubble walls	
4. we walk in the paths	
5. we take pictures	
6. entering in the farmers' fields	
7. we dispose of any litter properly	
8. we observe frogs and other animals	
9. we pick fruit from the farmers' trees	
10. we cut branches from the trees	

C. Flora and fauna

flora = plants
fauna = animals

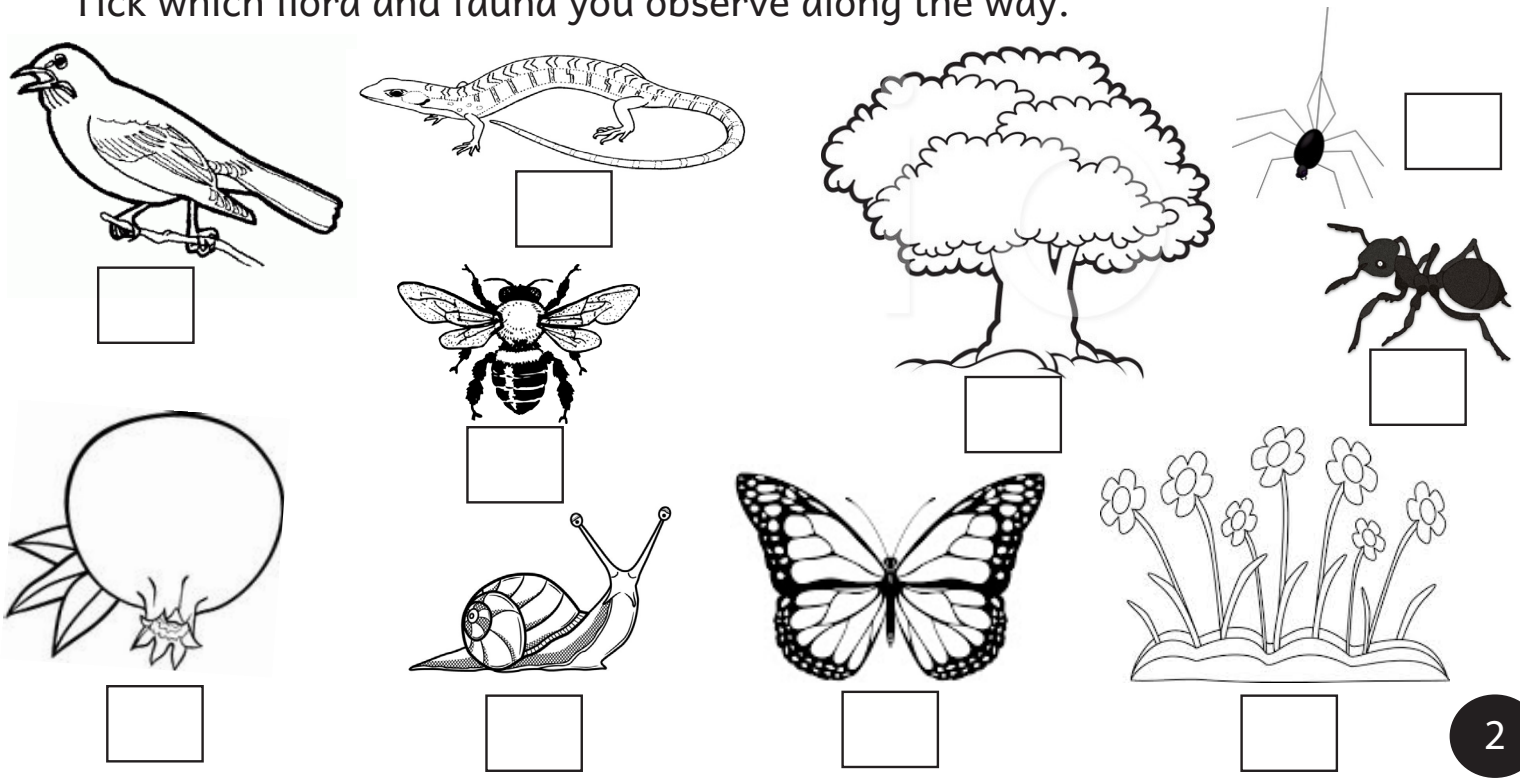

Tick which flora and fauna you observe along the way.

D. The watercourse

1. Where does the water come from?

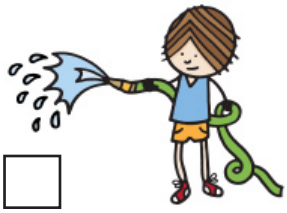

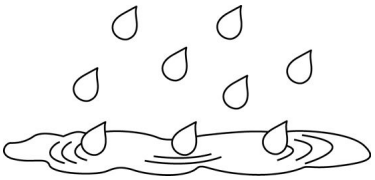

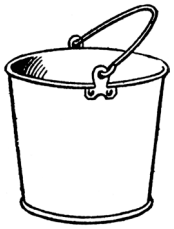

2.

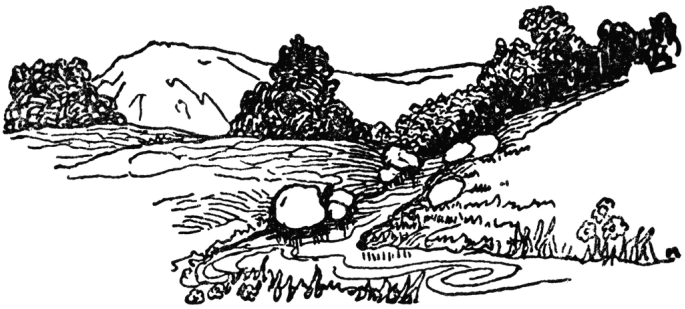

At Wied il-Lunzjata, the watercourse can be seen:

in winter only

after it rains

all year round

3. Which of these living things need water to survive?

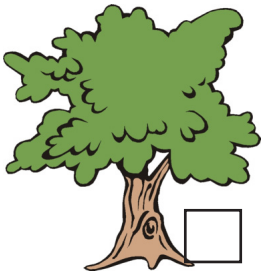

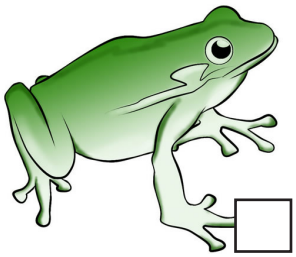

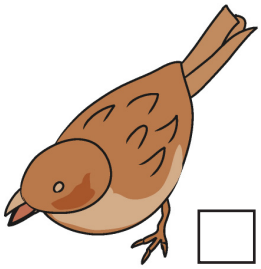

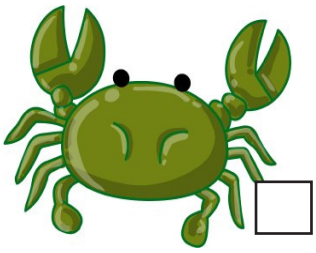

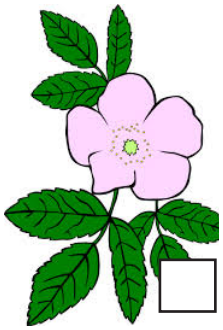

4.

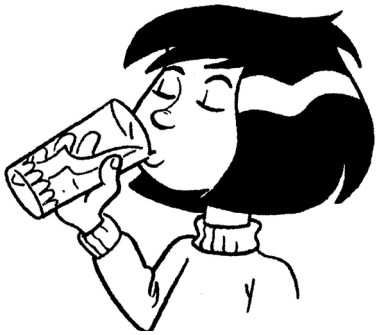

The watercourse at Wied il-Lunzjata provides water:

to irrigate the fields

for washing our hands

for drinking

for wildlife to live in

for swimming pools

5. The watercourse ends when it reaches:

Rabat

Malta

the sea

6. The spring water is:

fresh

salty

E. The colours of the seasons

1. Which season are we in?

spring ❑ summer ❑ autumn ❑ winter ❑

2.

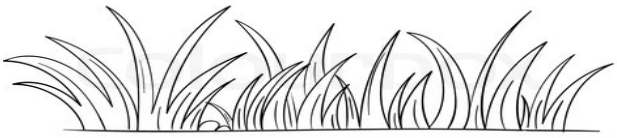

Look at the grass. Which colours can you see?

green ☐ grey ☐ brown ☐ yellow ☐

3. Mark the colours of the flowers which you spot around you.

yellow ☐ red ☐ white ☐ pink ☐ blue ☐

4.

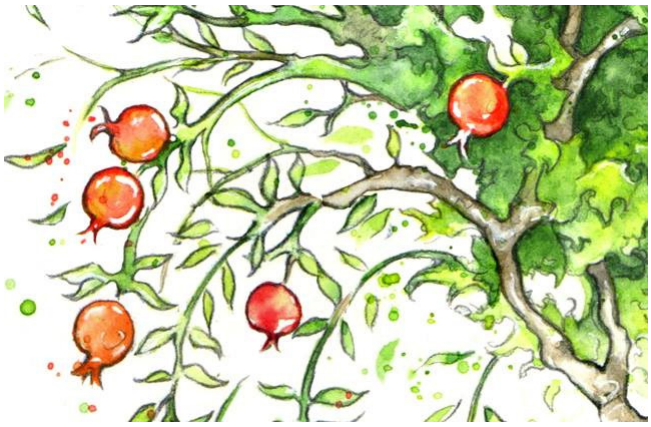

We are now in front of a pomegranate tree. Does it have any:

fruit ❑ green leaves ❑

flowers ❑ branches ❑

dried or yellow leaves ❑

F. How do you rate this fieldwork?

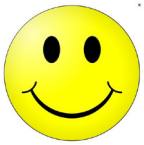

Mention one thing you liked.

_____

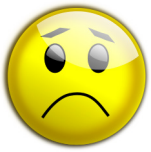

Mention one thing you did not like.

_____

Taħriġ għal wara ż-żjara

1.What is the name of the valley? _____

2. Which of these did you NOT see in the valley.

fields - houses - the sea - flowers - rocks

3. Match column A with column B

A.	B.
The watercourse at Lunzjata	live in the watercourse.
Farmers use the water to	in reservoirs.
Crabs and frogs	use wind energy to pump water.
Water pumps	irrigate their fields.
Reeds grow mostly	along the watercourse.
Water is stored	never dries up.

4.

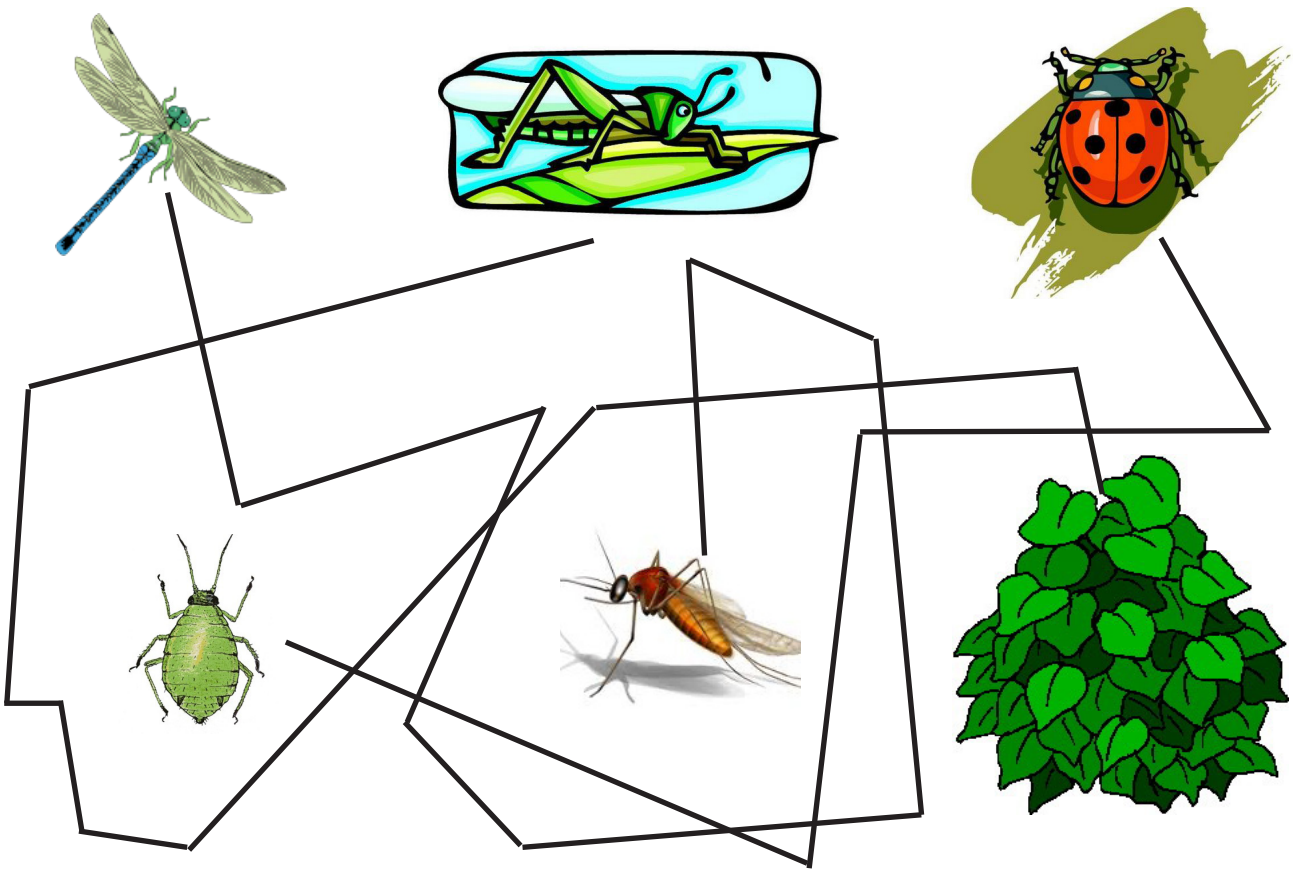

What do these insects eat?

5. Draw a circle around the only type of flora in the above pictures.